Area and perimeter

1 Use the words to complete the sentences.

perimeter	cm^2	cm	m
area	m^2	inside	around

_____ is the amount of space _____ a two-dimensional shape. It can be measured in units such as _____ or _____

_____ is the distance _____ a two-dimensional shape. It can be measured in units such as _____ or _____

2 Work out the areas and perimeters of the shapes.

a)

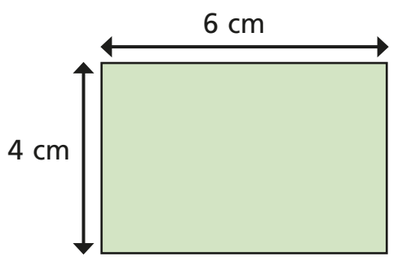

perimeter = ☐ cm

area = ☐ cm^2

b)

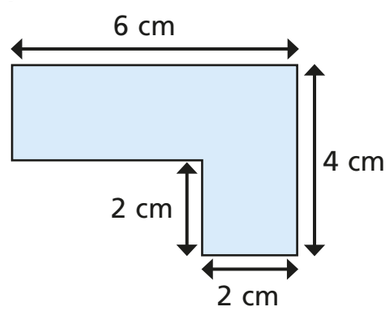

perimeter = ☐ cm

area = ☐ cm^2

3 Work out the missing values.

a)

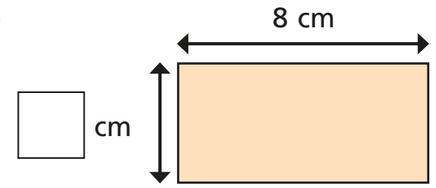

area = 32 cm^2

perimeter = ☐ cm

b)

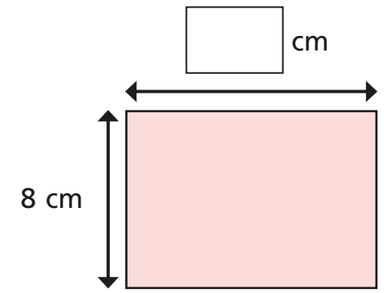

area = ☐ cm^2

perimeter = 40 cm

c)

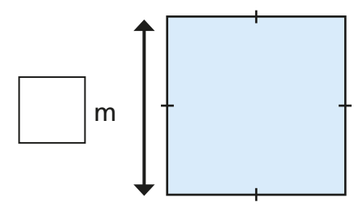

area = ☐ m^2

perimeter = 36 m

4 Work out the areas and perimeters of the shapes.

Shape A

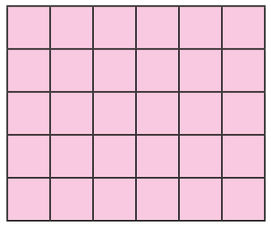

area = ☐ cm^2

perimeter = ☐ cm

Shape B

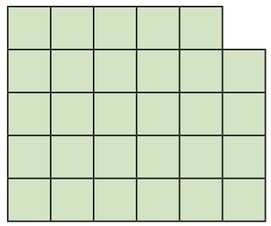

area = ☐ cm^2

perimeter = ☐ cm

What do you notice?

© White Rose Maths 2019

5

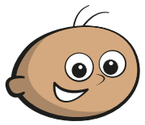

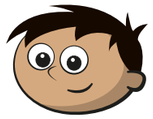

Tommy

If you start with a rectilinear shape, when you increase the area, the perimeter will increase.

Amir

It depends on the shape.

Who do you agree with? _____

Draw some examples to support your answer.

1 cm

1 cm

6 Two rectilinear shapes, A and B, each have an area of 12 squares.

- Shape A has the largest perimeter possible.
- Shape B has the smallest perimeter possible.

Draw shapes A and B.

1 cm

1 cm

What do you notice?

7 Mr Jones has 50 m of fencing.

He wants to make a rectilinear enclosure using all the fencing.

a) Draw an example of a shape he could make. Give units on your diagram.

b) What is the greatest possible area of the enclosure?

c) What is the smallest possible area of the enclosure?

© White Rose Maths 2019