Measure perimeter

1 What is the length of each line?

a)

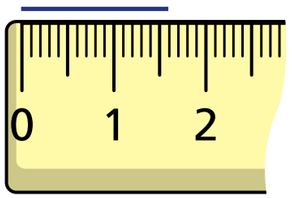

b)

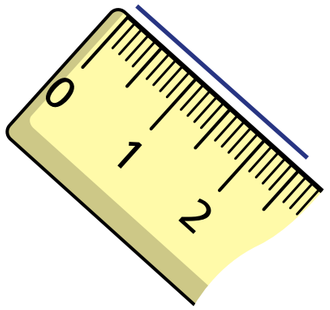

c)

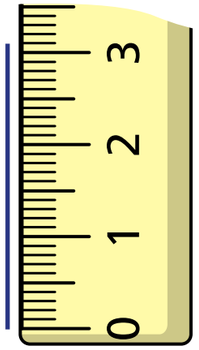

d)

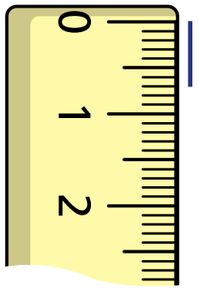

2

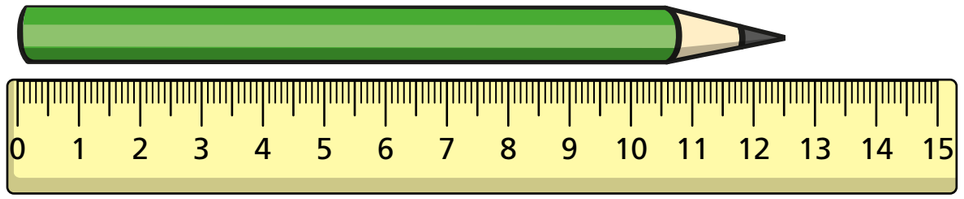

How long is the pencil?

3

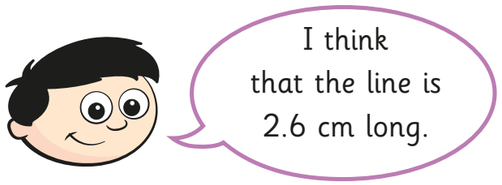

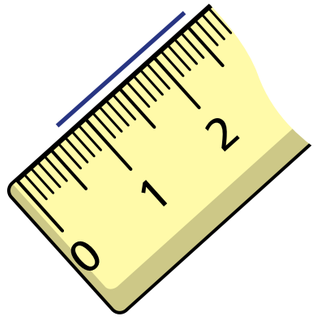

Dexter is measuring the length of a line.

Do you agree with Dexter? _____

Explain why.

_____

_____

4 Measure the sides of the shape to work out the perimeter.

a)

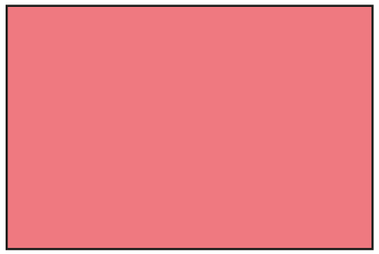

b)

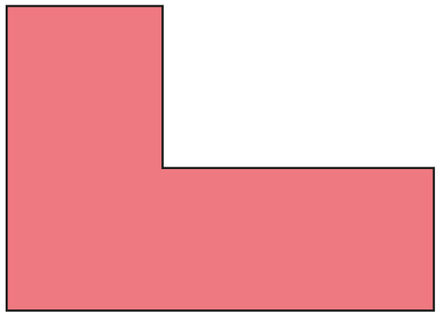

How many sides did you have to measure for each shape?

© White Rose Maths 2019

5 By measuring, work out the perimeter of these shapes.

a)

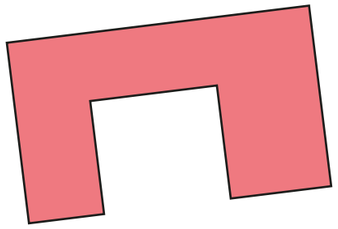

b)

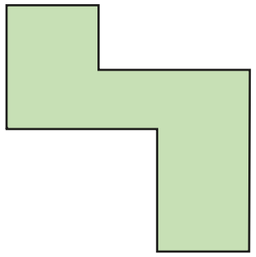

6

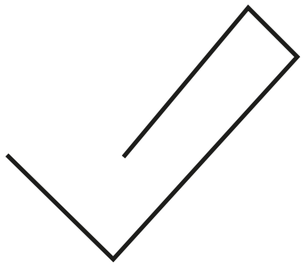

Complete the shape so that it has a perimeter of 15.6 cm.

7 Draw a quadrilateral and pentagon with a perimeter of 10 cm.

8

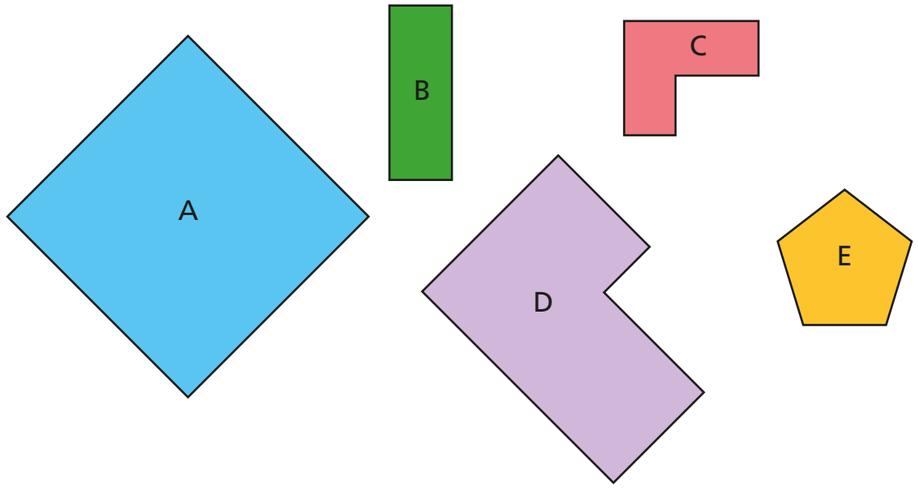

Sort the shapes into the correct categories.

	Regular	Irregular
Perimeter less than 10 cm		
Perimeter greater than 10 cm		

© White Rose Maths 2019